Start with 1.
Now add 1 more.
What is the sum?

www.AllOurDays.com

Start with 1.
Now add 2 more.
What is the sum?

www.AllOurDays.com

Start with 1.
Now add 3 more.
What is the sum?

www.AllOurDays.com

Start with 1.
Now add 4 more.
What is the sum?

www.AllOurDays.com

Build 2.
Now add 1 more.
What is the sum?

www.AllOurDays.com

Build 2.
Now add 2 more.
What is the sum?

www.AllOurDays.com

Build 2.
Now add 3 more.
What is the sum?

www.AllOurDays.com

Build 2.
Now add 4 more.
What is the sum?

www.AllOurDays.com

Build 3.

Now add 1 more.

What is the sum?

www.AllOurDays.com

Build 3.

Now add 2 more.

What is the sum?

www.AllOurDays.com

Build 3.

Now add 3 more.

What is the sum?

www.AllOurDays.com

Build 3.

Now add 4 more.

What is the sum?

www.AllOurDays.com

Build 4.
Now add 1 more.
What is the sum?

www.AllOurDays.com

Build 4.
Now add 2 more.
What is the sum?

www.AllOurDays.com

Build 4.
Now add 3 more.
What is the sum?

www.AllOurDays.com

Build 4.
Now add 4 more.
What is the sum?

www.AllOurDays.com

Build 5.
Now add 1 more.
What is the sum?

www.AllOurDays.com

Build 5.
Now add 2 more.
What is the sum?

www.AllOurDays.com

Build 5.
Now add 3 more.
What is the sum?

www.AllOurDays.com

Build 5.
Now add 4 more.
What is the sum?

www.AllOurDays.com

Start with 1.
Now add 5 more.
What is the sum?

www.AllOurDays.com

Build 2.
Now add 5 more.
What is the sum?

www.AllOurDays.com

Build 3.
Now add 5 more.
What is the sum?

www.AllOurDays.com

Build 4.
Now add 5 more.
What is the sum?

www.AllOurDays.com

Build 5.

Now add 5 more.

What is the sum?

www.AllOurDays.com